The Treble Clef Spaces

Name:_____

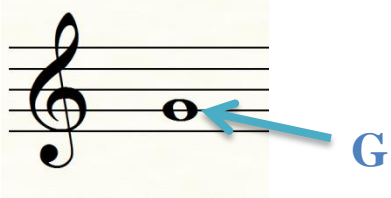

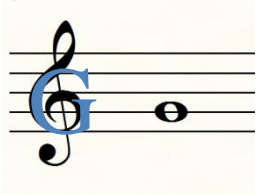

We know that the **treble clef** circles around the note G, and that it looks like a fancy G.

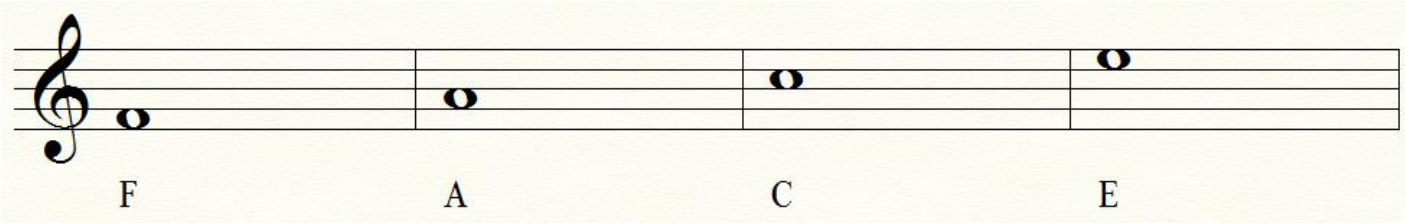

Here are the names of the treble clef **spaces**:

Write the names under each treble clef note below:

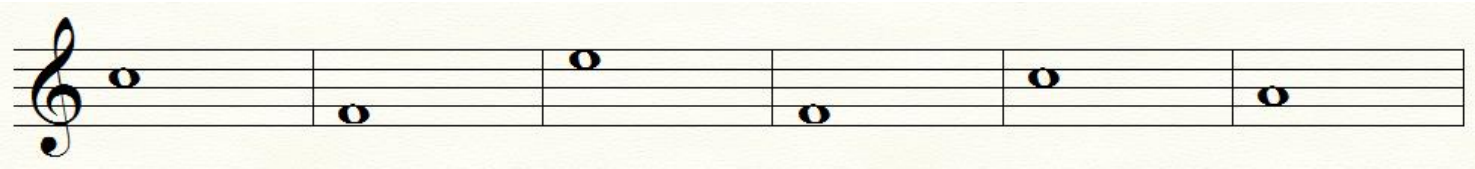

© 2015 janet Fryer www.janetFryer.com

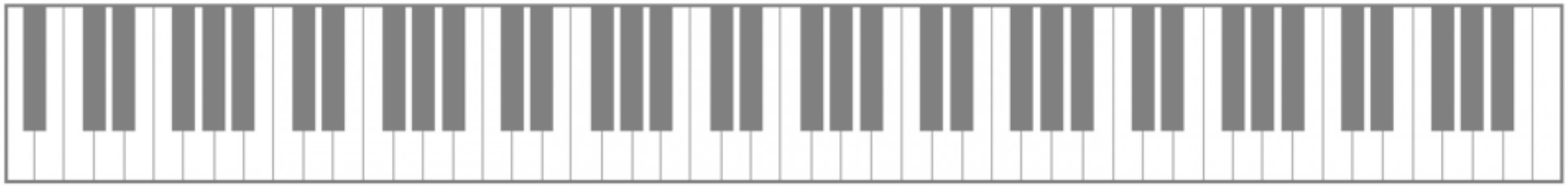

Trace the treble clef, then trace each note and write its name below.

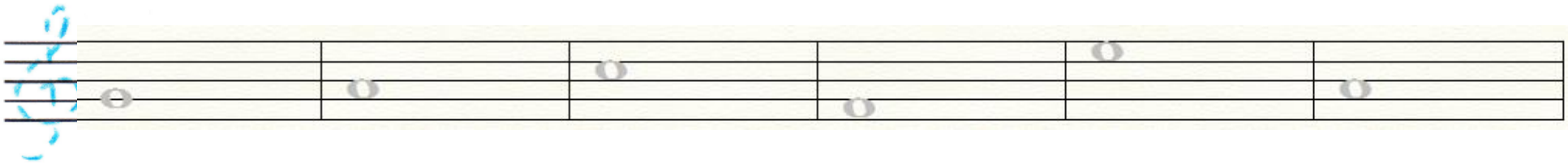

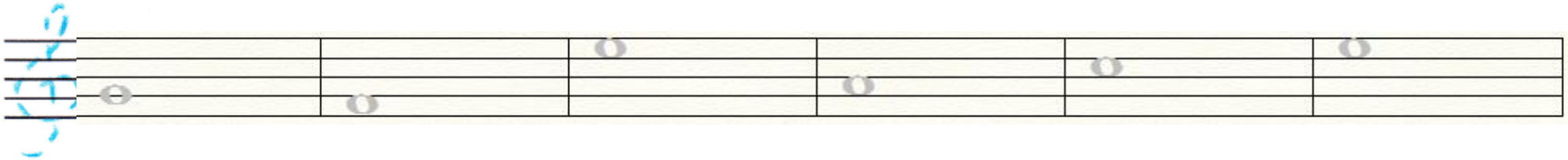

Trace the treble clef, then write in the named notes.

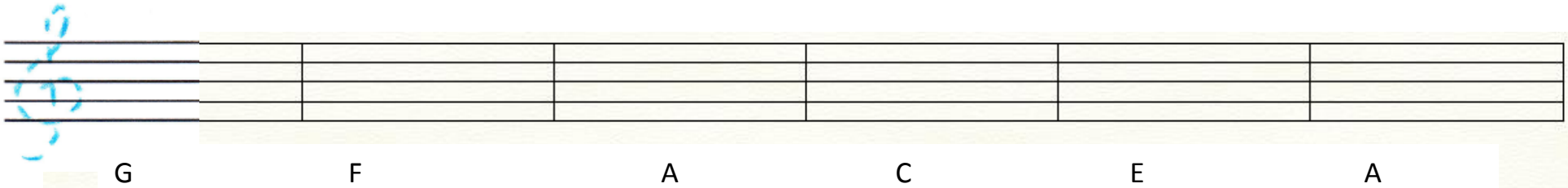

G F A C E A

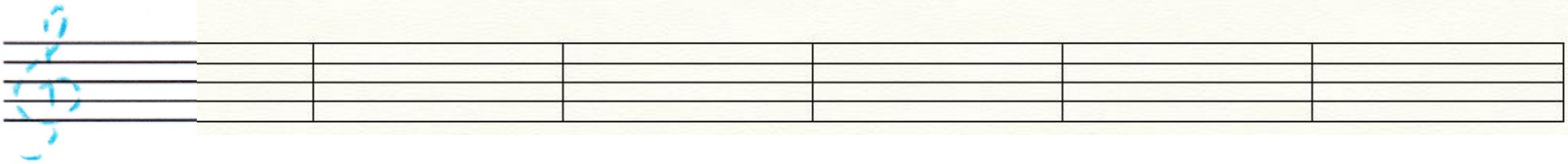

G C A F A E

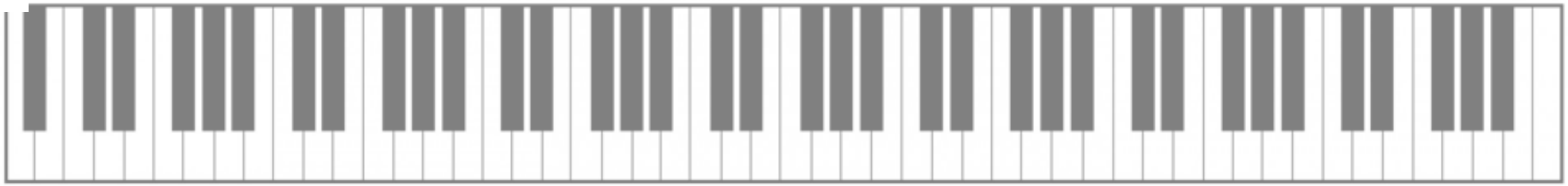

© 2015 Janet Fryer www.JanetFryer.com