The Staff Spaces

Name:_____

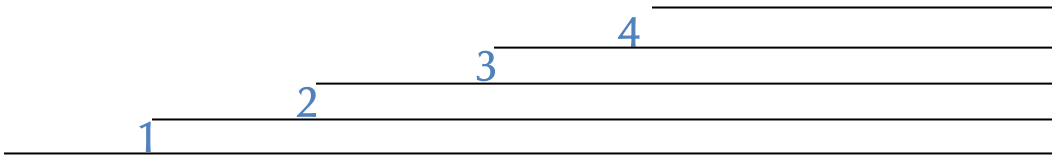

We number the spaces on the **staff** from the bottom up (the same way we number the lines.)

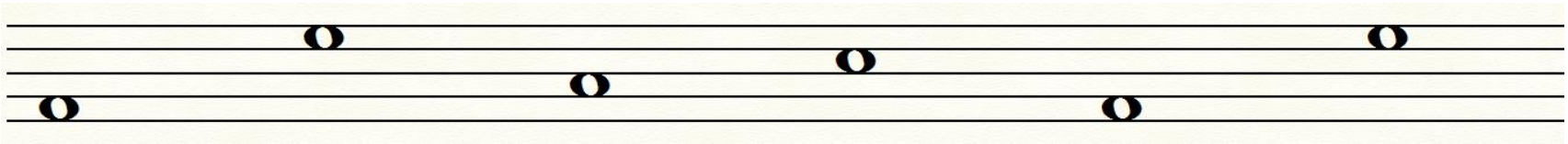

Write the space number that these notes are on:

_____ _____ _____ _____ _____ _____

© 2015 Janet Fryer www.janetFryer.com

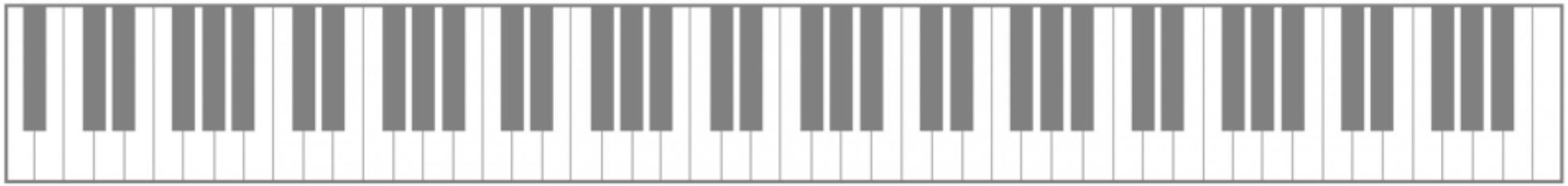

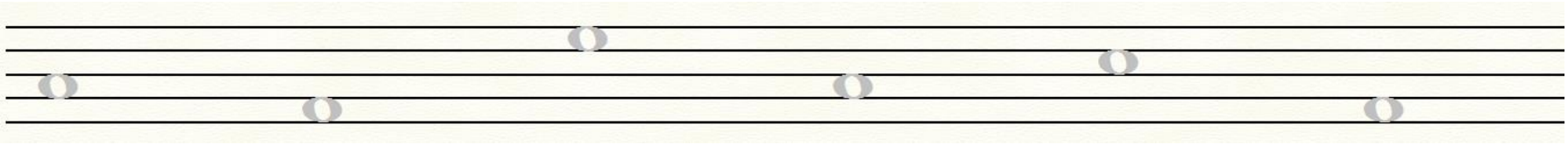

Trace the notes below.

Write the space number that the note is on.

Draw a new note on the same space.

_____ _____ _____ _____ _____ _____

Draw notes on the spaces indicated.

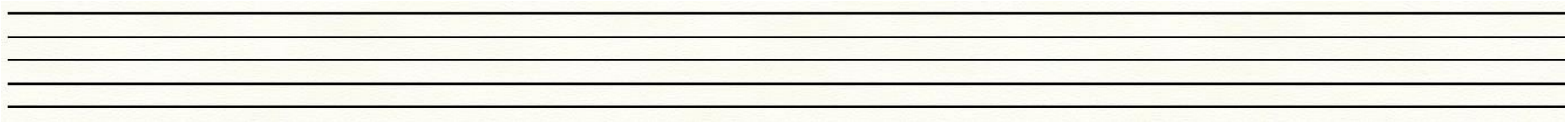

1 2 3 4 1

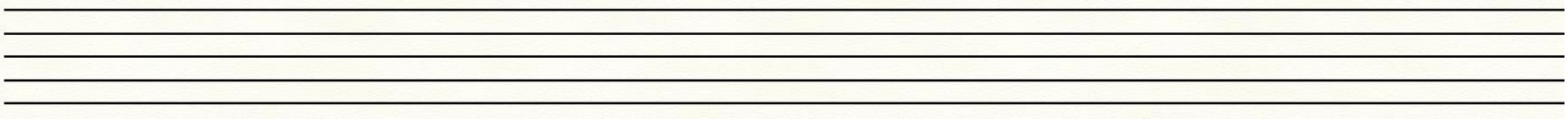

3 1 4 2 1

© 2015 Janet Fryer www.janetFryer.com

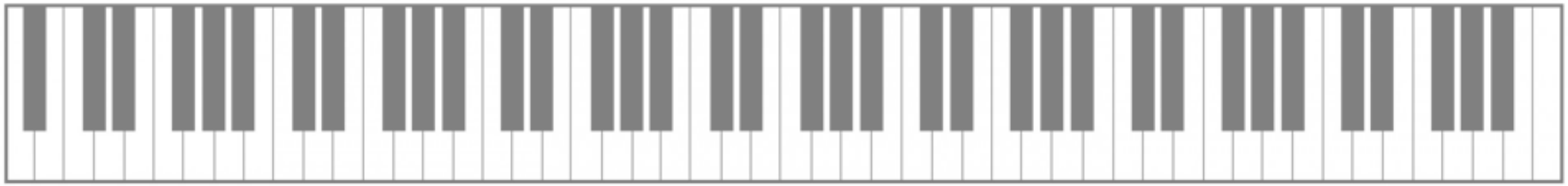